CliftonCorbin.com
Financial literacy for parents & their kids

Counting Coins

Write the total amount of money

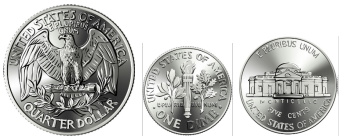

= _____

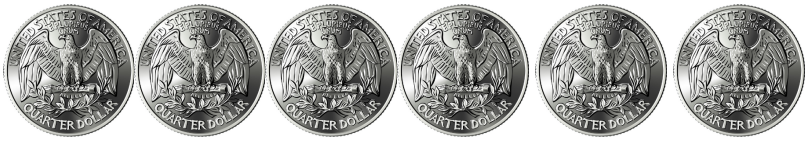

= _____

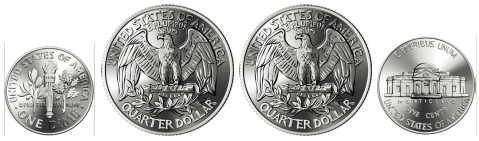

= _____

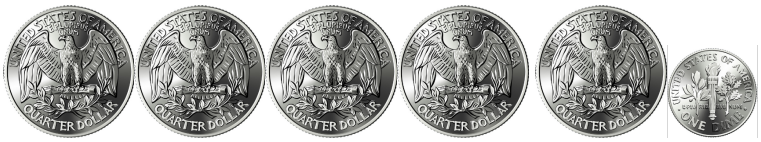

= _____

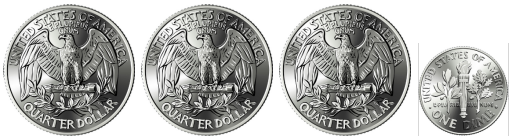

= _____

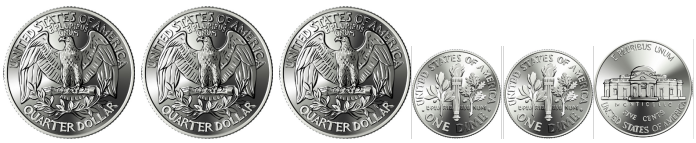

= _____

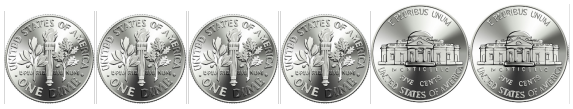

= _____

Visit CliftonCorbin.com for more resources.